Chapter 4
Lesson 5

Name _____ Date _____

Addition and Subtraction

NCTM Standards 1, 2, 6, 9, 10

What is missing? Draw the symbols and write the numbers.

1. 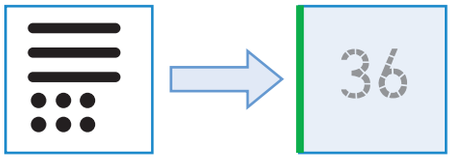

2. 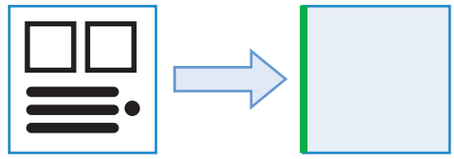

3. 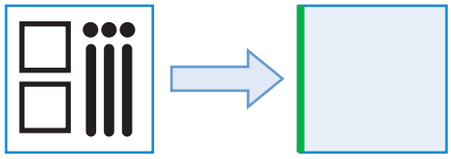

4. 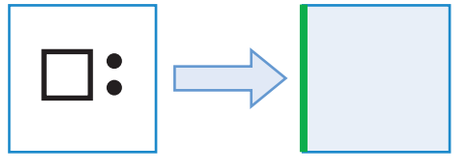

5. 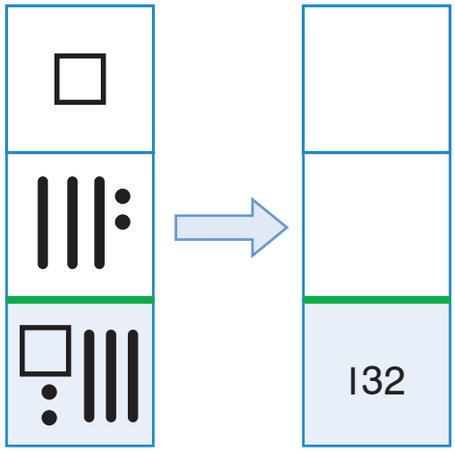

6. 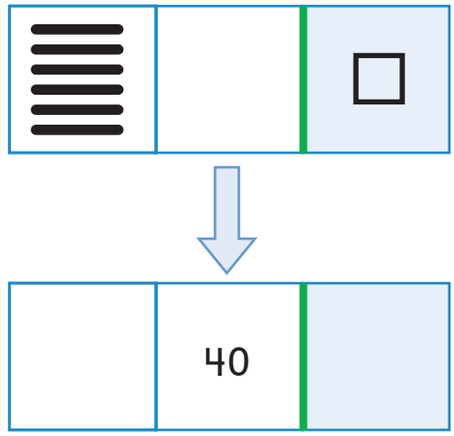

7. 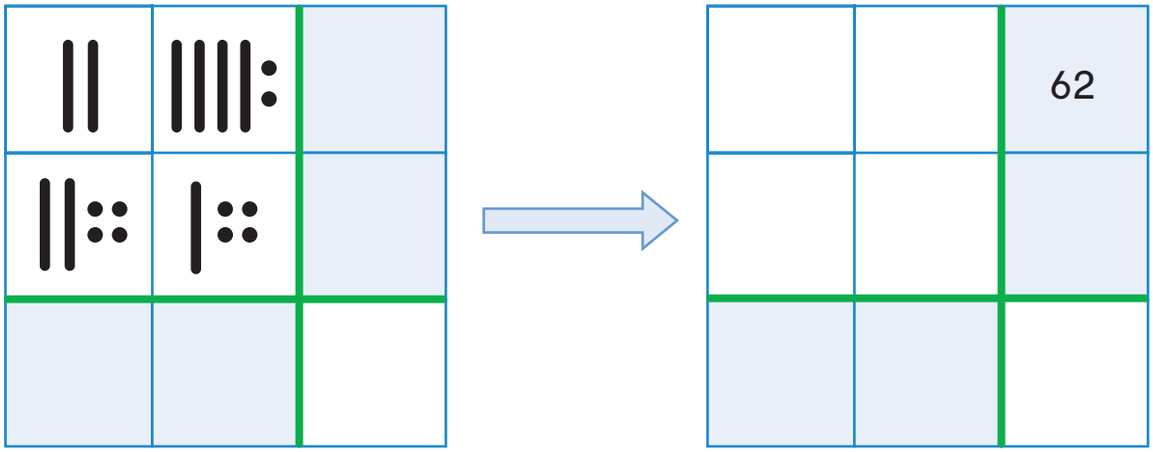

© Education Development Center, Inc.

NOTE: Your child is learning to add and subtract two- and three-digit numbers using Cross Number Puzzles.

What is missing? Draw the symbols and write the numbers.

8.

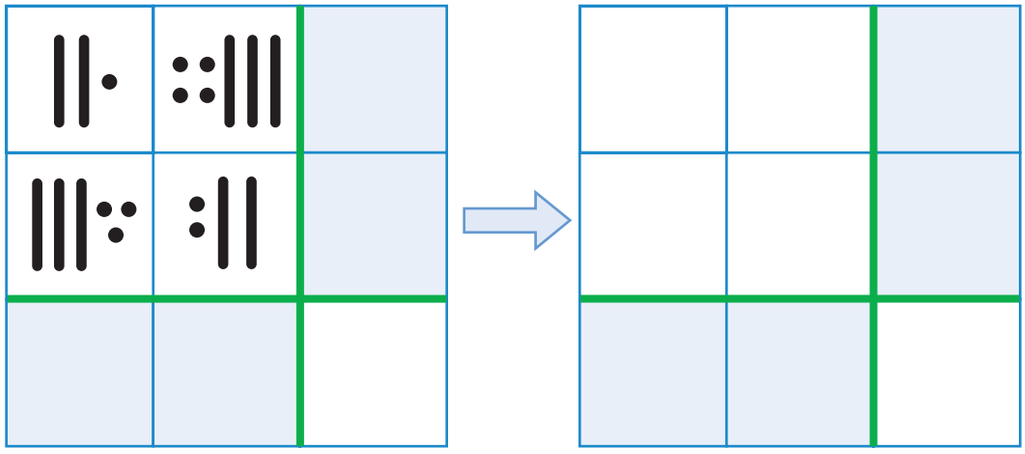

9.

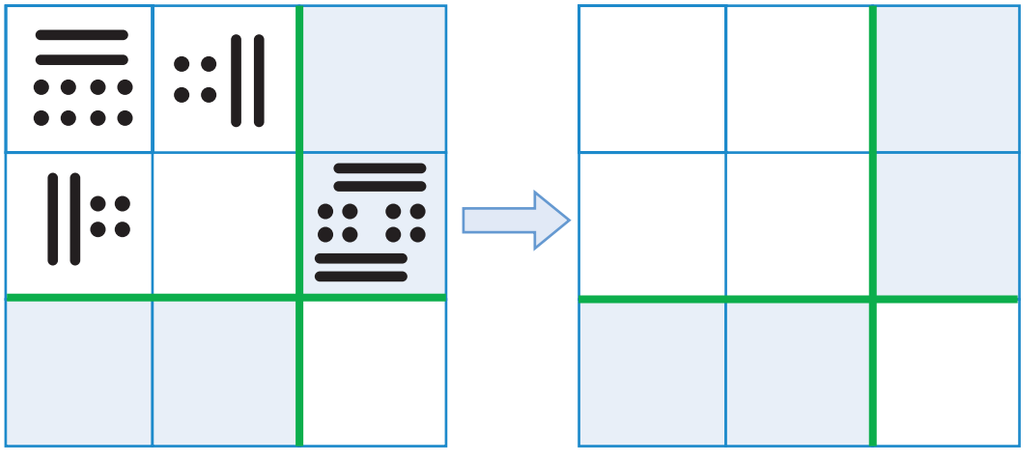

Challenge

10.

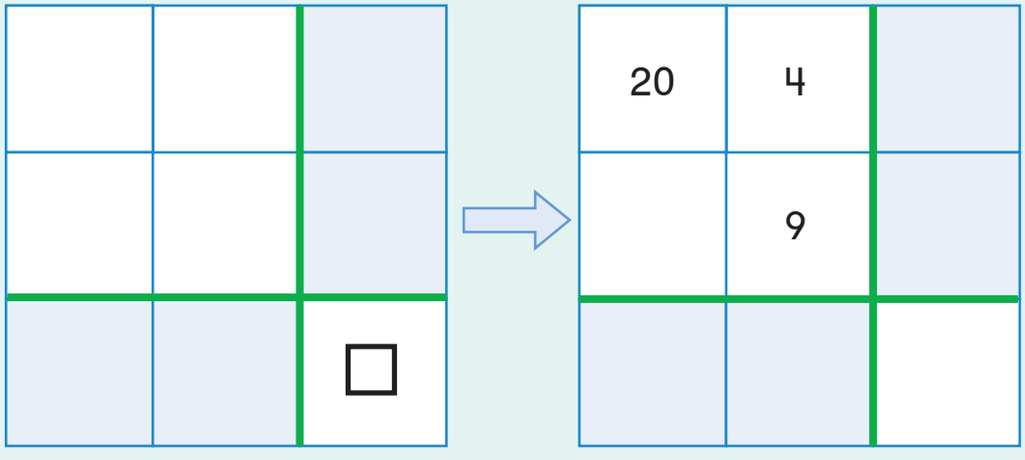

What is missing?

© Education Development Center, Inc.