Name _____ Date _____

Practice
Lesson 5

Adding and Subtracting with 10

How much is 10¢ more?

1.

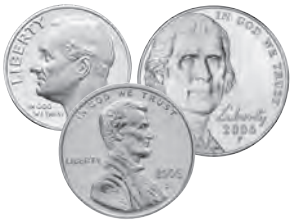

+

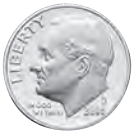

=

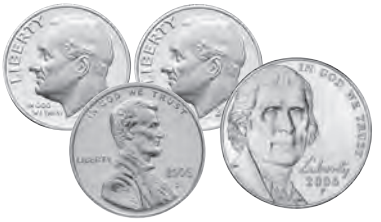

_____ ¢ + _____ ¢ = _____ ¢

2.

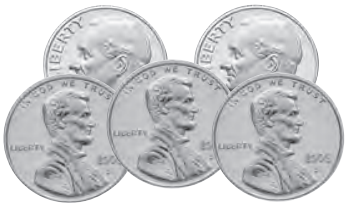

+

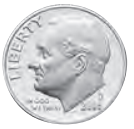

=

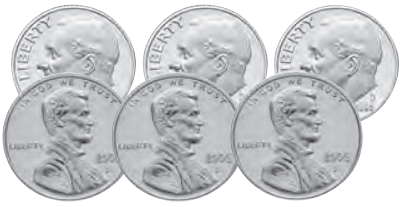

_____ ¢ + _____ ¢ = _____ ¢

3.

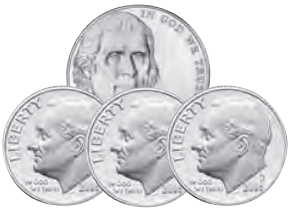

+

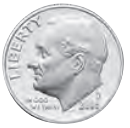

=

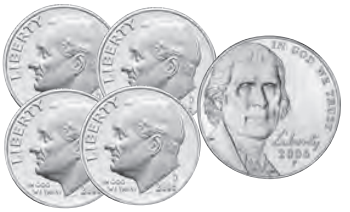

_____ ¢ + _____ ¢ = _____ ¢

4.

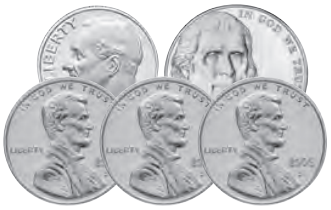

+

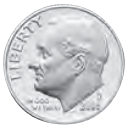

=

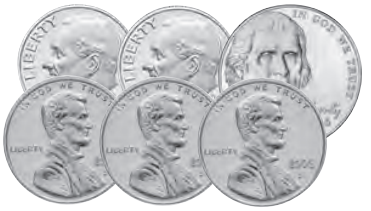

_____ ¢ + _____ ¢ = _____ ¢

© Education Development Center, Inc.